Naming Fractions

Name:

Determine which letter best describes the shaded portion.

1)

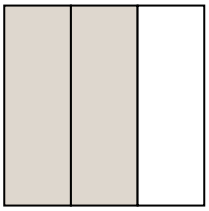

A. two-thirds
B. two-fourths
C. two-halves

2)

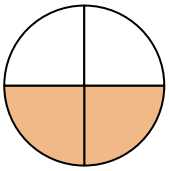

A. four-fourths
B. two-fourths
C. one-half

3)

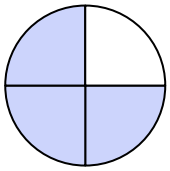

A. three-fourths
B. four-quarters
C. two-halves

4)

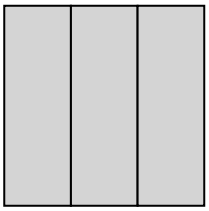

A. three-thirds
B. one-fourth
C. two-halves

5)

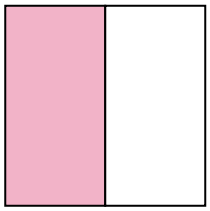

A. one-half
B. two-halves
C. two-quarters

6)

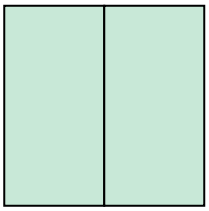

A. one-fourth
B. two-fourths
C. two-halves

7)

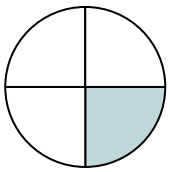

A. two-halves
B. three-fourths
C. one-fourth

8)

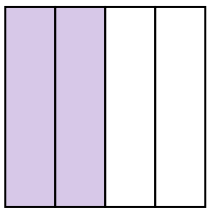

A. two-fourths
B. three-fourths
C. four-fourths

9)

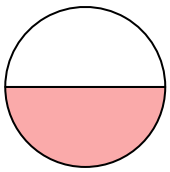

A. two-halves
B. four-fourths
C. one-half

10)

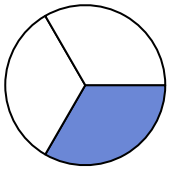

A. two-halves
B. one-third
C. two-fourths

11)

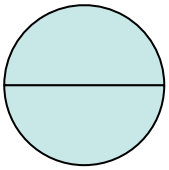

A. two-halves
B. three-fourths
C. four-quarters

12)

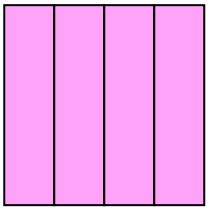

A. one-quarter
B. two-quarters
C. four-fourths

Answers

1. _____
2. _____
3. _____
4. _____
5. _____
6. _____
7. _____
8. _____
9. _____
10. _____
11. _____
12. _____

1-10	92	83	75	67	58	50	42	33	25	17
11-12	8	0								

Naming Fractions

Name: **Answer Key**

Determine which letter best describes the shaded portion.

1)

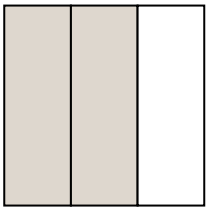

A. two-thirds
B. two-fourths
C. two-halves

2)

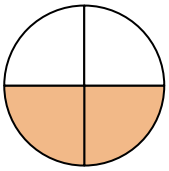

A. four-fourths
B. two-fourths
C. one-half

3)

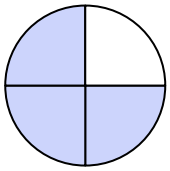

A. three-fourths
B. four-quarters
C. two-halves

4)

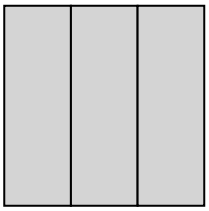

A. three-thirds
B. one-fourth
C. two-halves

5)

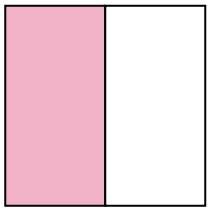

A. one-half
B. two-halves
C. two-quarters

6)

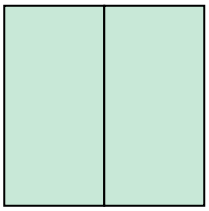

A. one-fourth
B. two-fourths
C. two-halves

7)

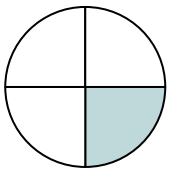

A. two-halves
B. three-fourths
C. one-fourth

8)

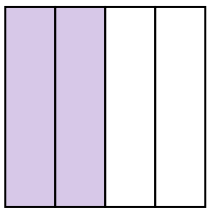

A. two-fourths
B. three-fourths
C. four-fourths

9)

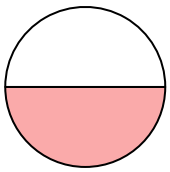

A. two-halves
B. four-fourths
C. one-half

10)

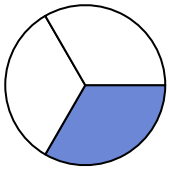

A. two-halves
B. one-third
C. two-fourths

11)

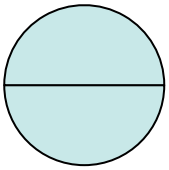

A. two-halves
B. three-fourths
C. four-quarters

12)

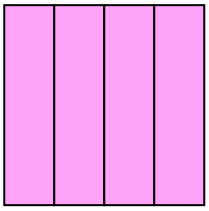

A. one-quarter
B. two-quarters
C. four-fourths

Answers

1. A
2. B
3. A
4. A
5. A
6. C
7. C
8. A
9. C
10. B
11. A
12. C

1-10	92	83	75	67	58	50	42	33	25	17
11-12	8	0								